1. Name
2. Measure
3. What numbers did you use inside and outside

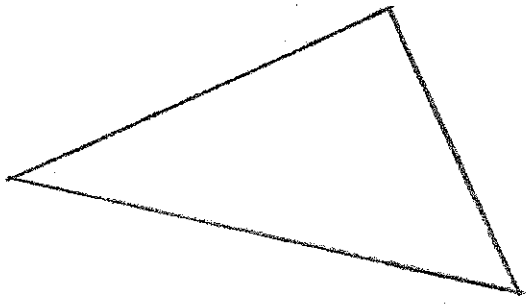

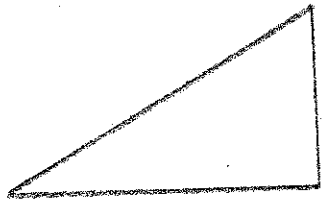

Bonus

- Measure the angles inside the triangle
- Add them together

Bonus.

1 Draw a 70° Angle, 90° Angle & 120° angle

A

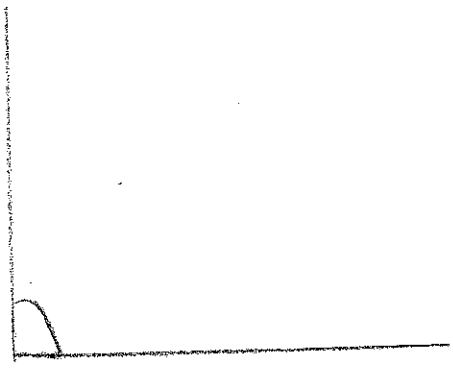

B

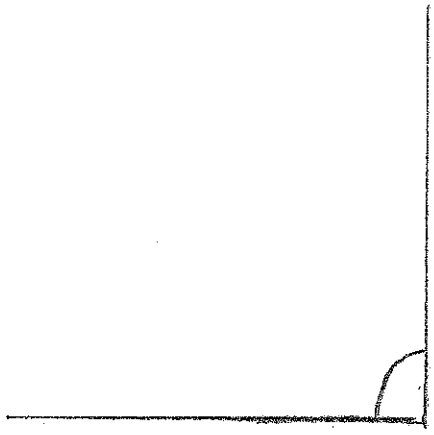

C

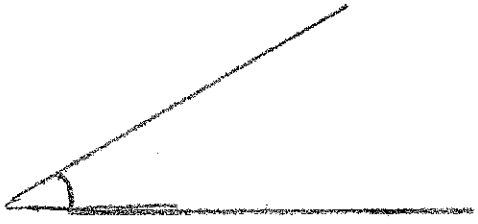

D

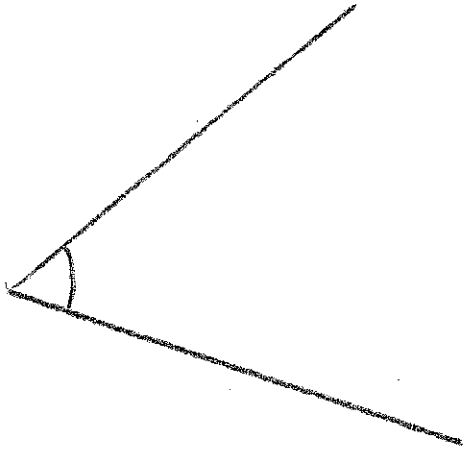

e

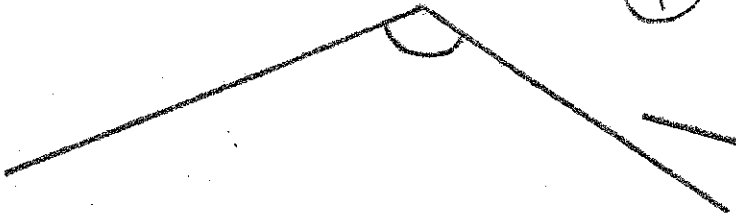

f

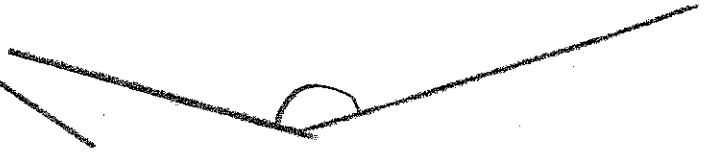

g

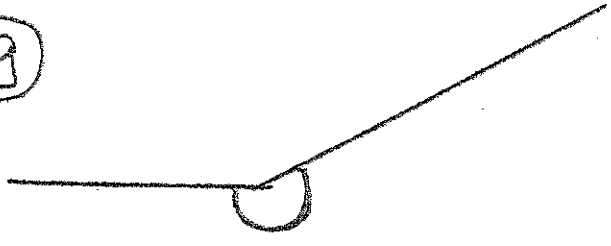

h

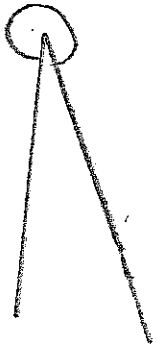