How much money altogether? Count the coins. Remember to use the ¢ symbol.

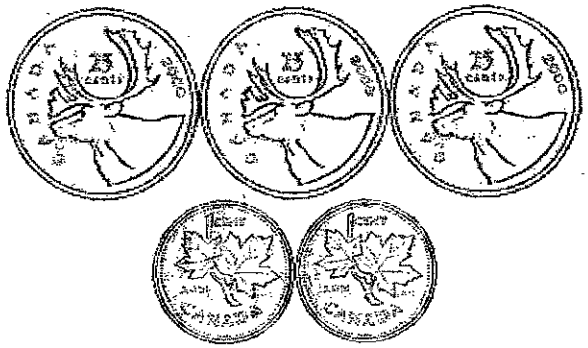

_____

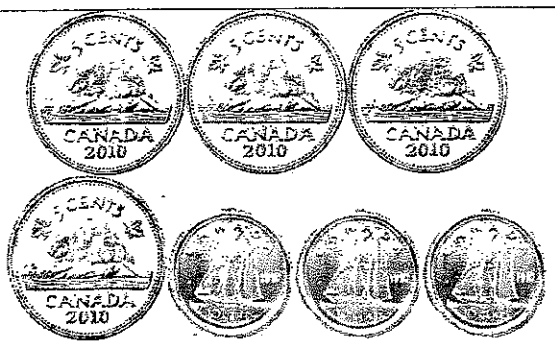

_____

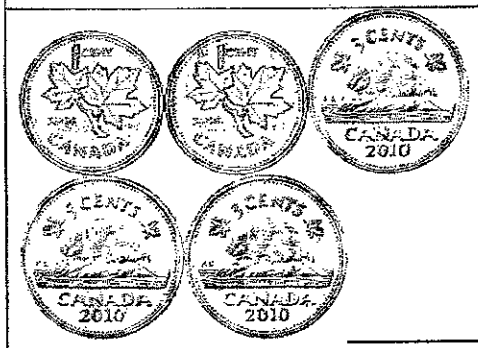

_____

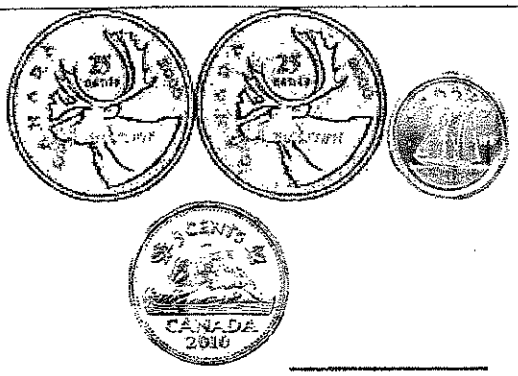

_____

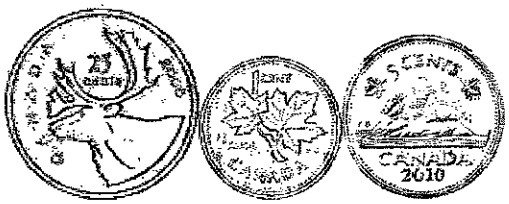

_____

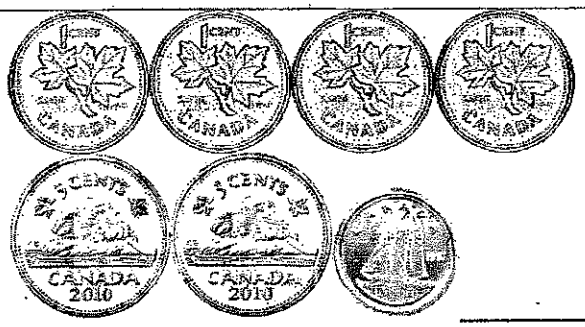

_____

Complete the number patterns.

43, 41, _____, _____, _____, _____.

20, 18, 16, _____, _____, _____, _____.

60, 62, 64, _____, _____, _____, _____.

73, 71, _____, _____, _____, _____.

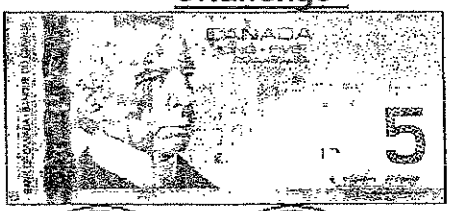

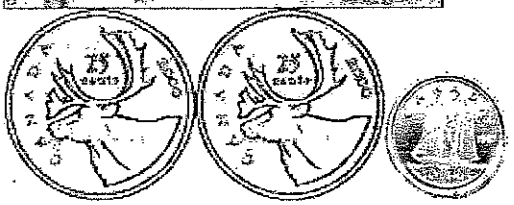

Challenge:

_____